Ordering Coins and Notes

Copy and paste the coins and notes below and arrange them from smallest value to largest value in the boxes.

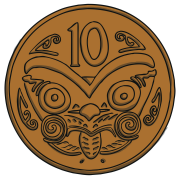	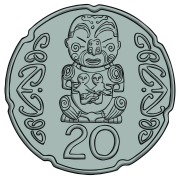	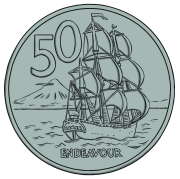	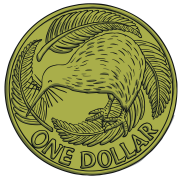	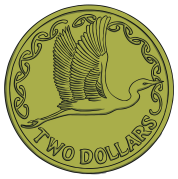	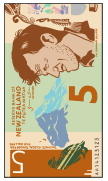	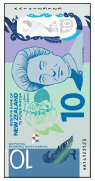	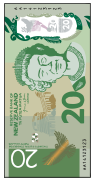	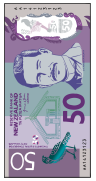	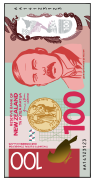

Smallest value

Largest value

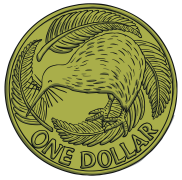	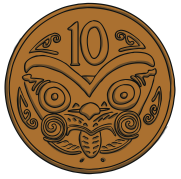	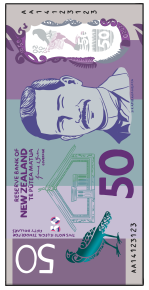	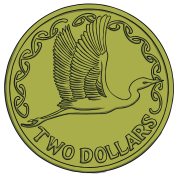	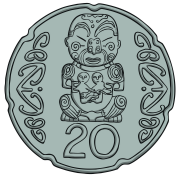	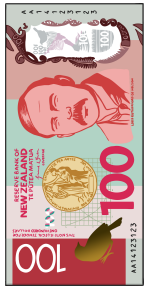	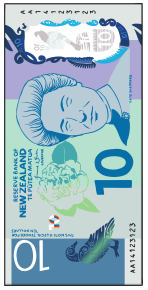	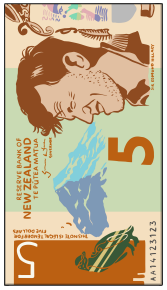	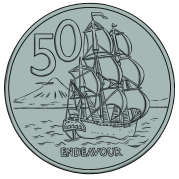	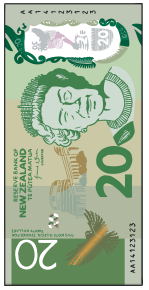

Representing Amounts of Money in Cash and Coin

Represent 50 cents in New Zealand dollars.

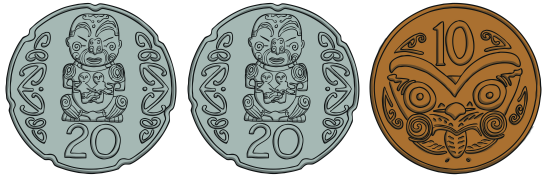

Represent $1 in New Zealand dollars using the fewest coins possible.

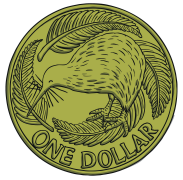

Represent $2.40 in New Zealand dollars.

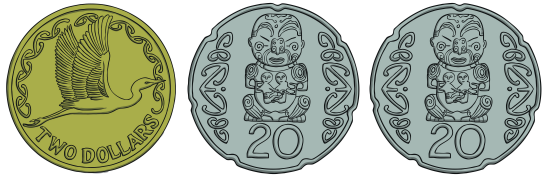

Represent $3 using a combination of coins and/or bills.

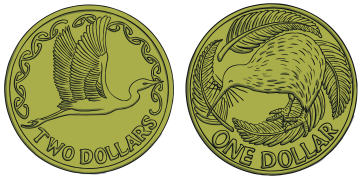

Represent $5.50 in New Zealand dollars using the least number of coins.

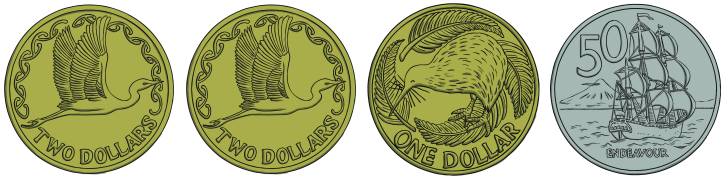

Represent 70 cents in New Zealand dollars using only 20-cent coins.

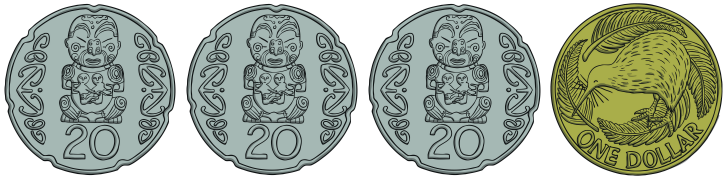

Represent $4.20 using a combination of coins and/or bills.

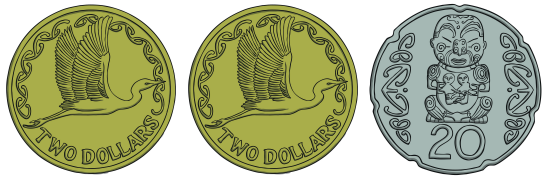

Represent $10 in New Zealand dollars using the fewest number of coins.

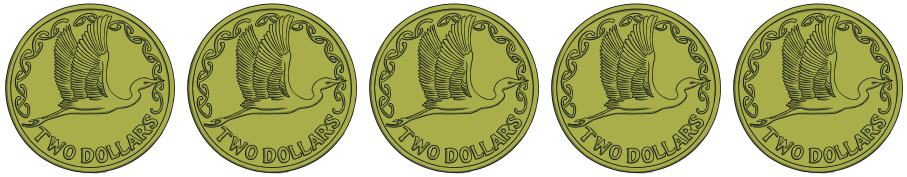

Represent $2.75 in New Zealand dollars without using any 5-cent coins.

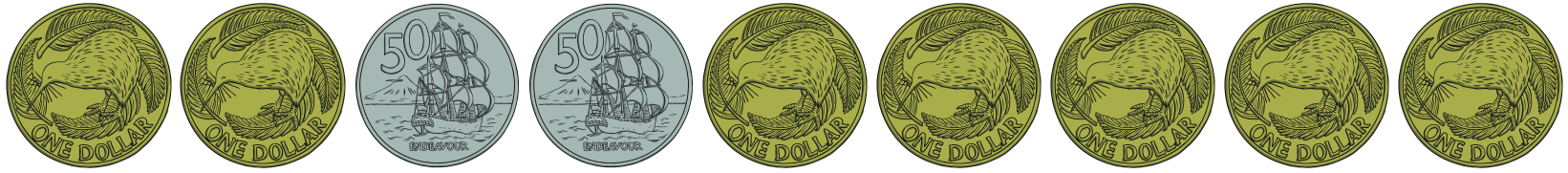

Represent 60 cents in New Zealand dollars using only 10-cent and 50-cent coins.

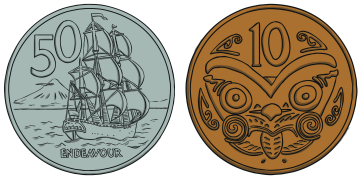

Represent $6.30 using a combination of coins and/or bills.

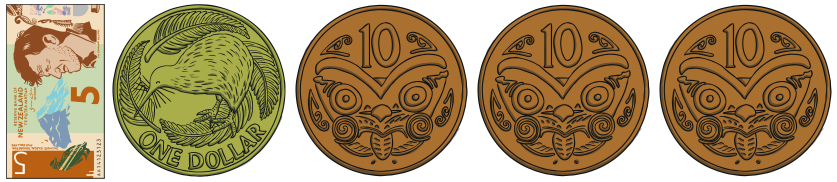

Represent $8.45 in New Zealand dollars without using any 5-cent coins.

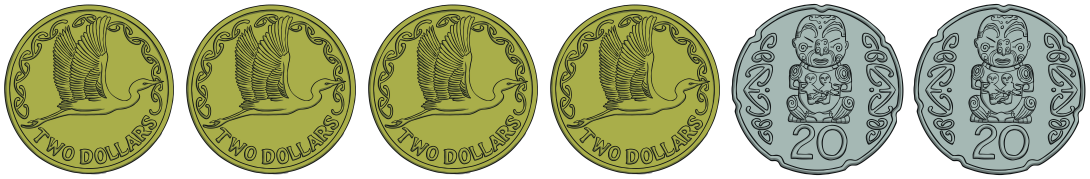

Represent $1.50 in New Zealand dollars.

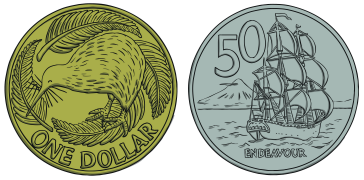

Represent $7 in New Zealand dollars using only 50-cent and 20-cent coins.

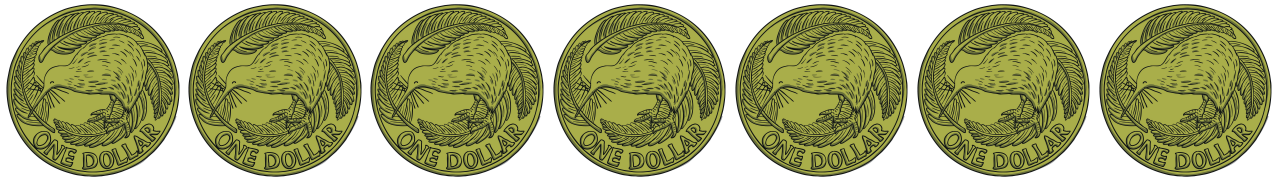

Represent $15.90 in New Zealand dollars using a combination of coins and/or bills.

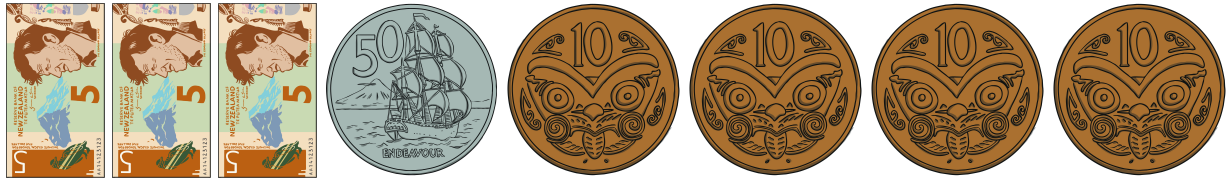